© Hatier 2021 - Reproduction autorisée pour une classe seulement.

Agrandissement (1)

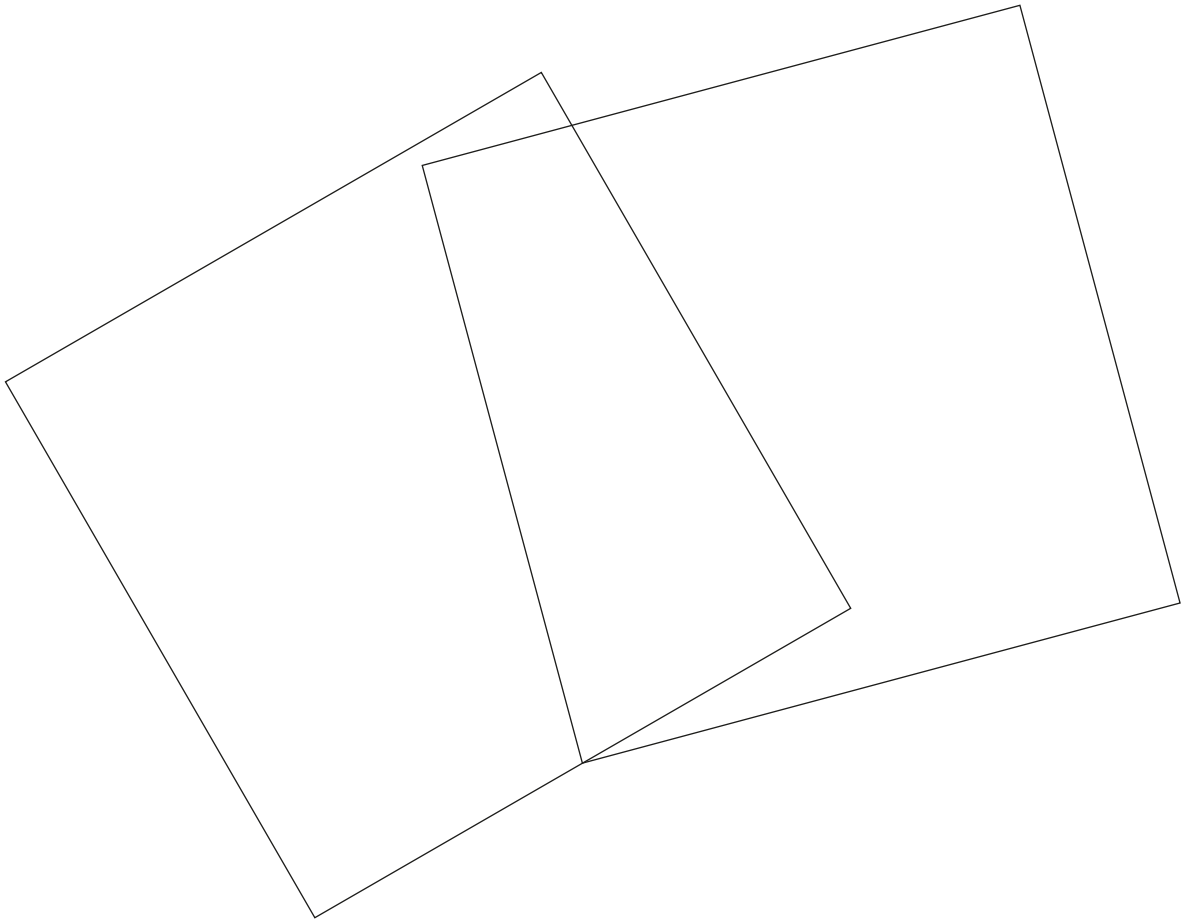

Figure 2

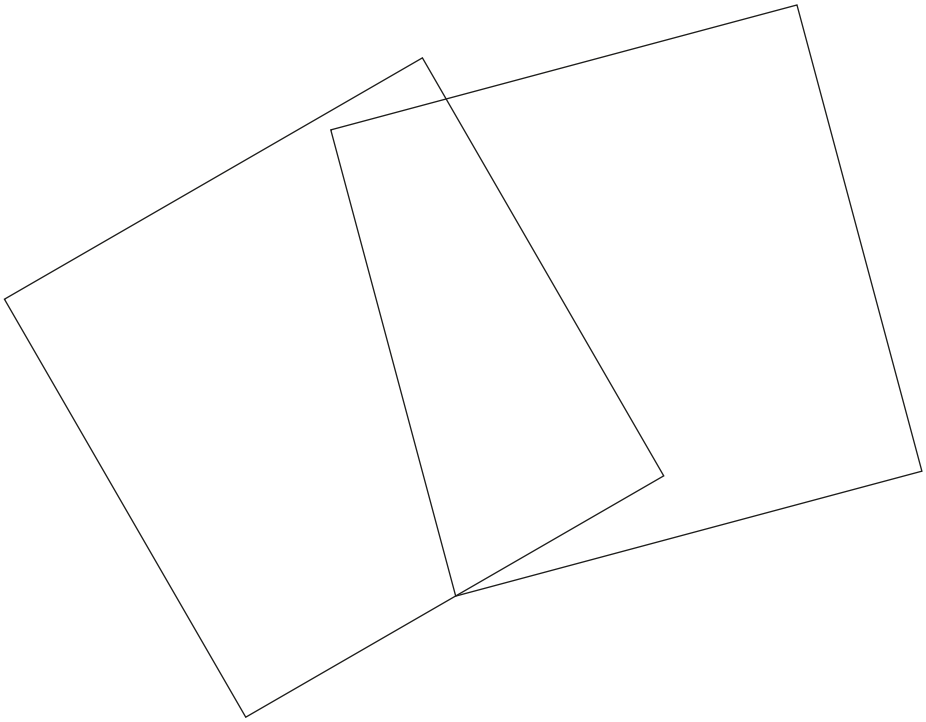

Figure 1

© Hatier 2021 - Reproduction autorisée pour une classe seulement.

Agrandissement (2)

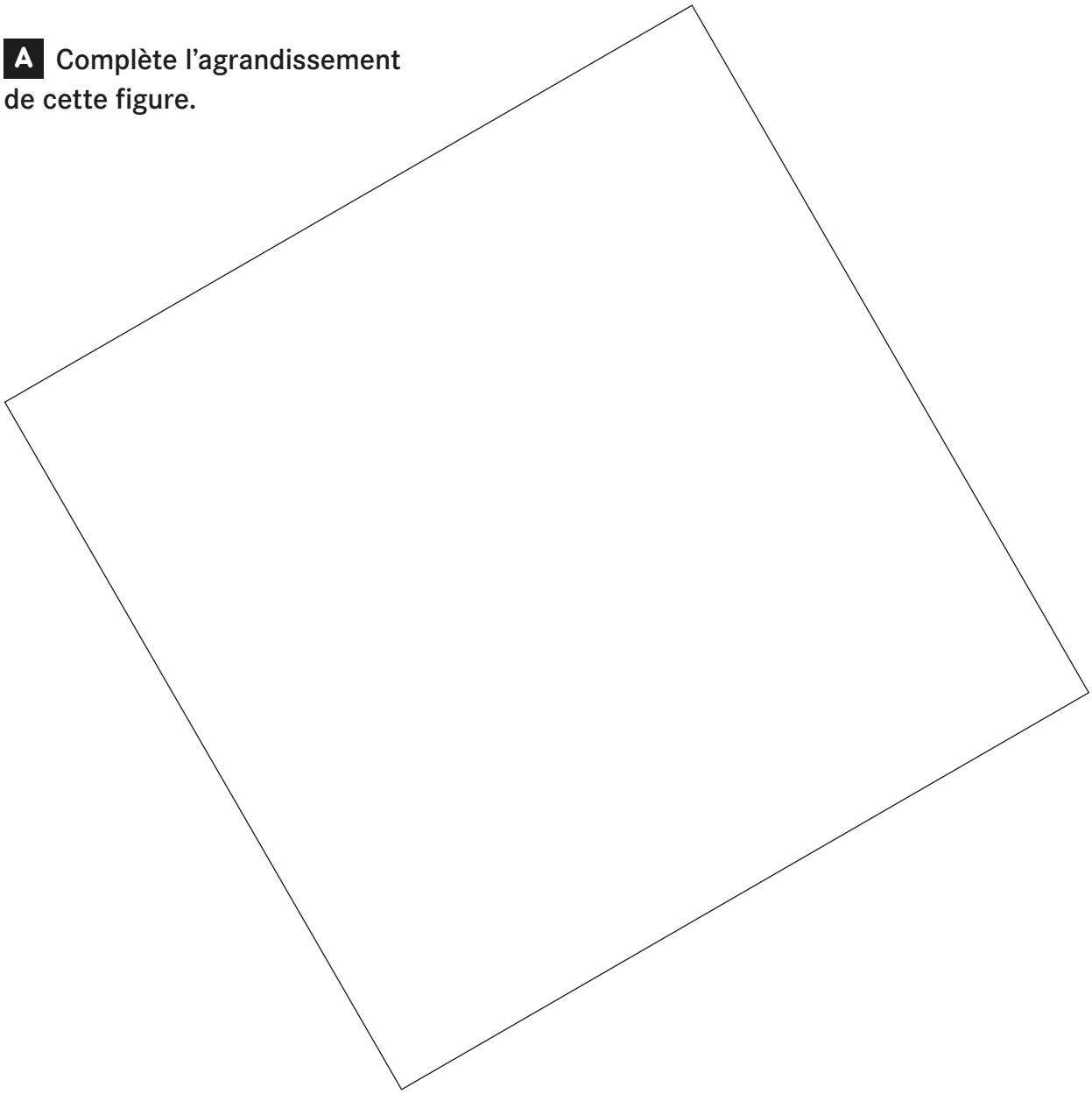

Figure 3

A Complète l'agrandissement de cette figure.

© Hatier 2021 - Reproduction autorisée pour une classe seulement.

Agrandissement (3)

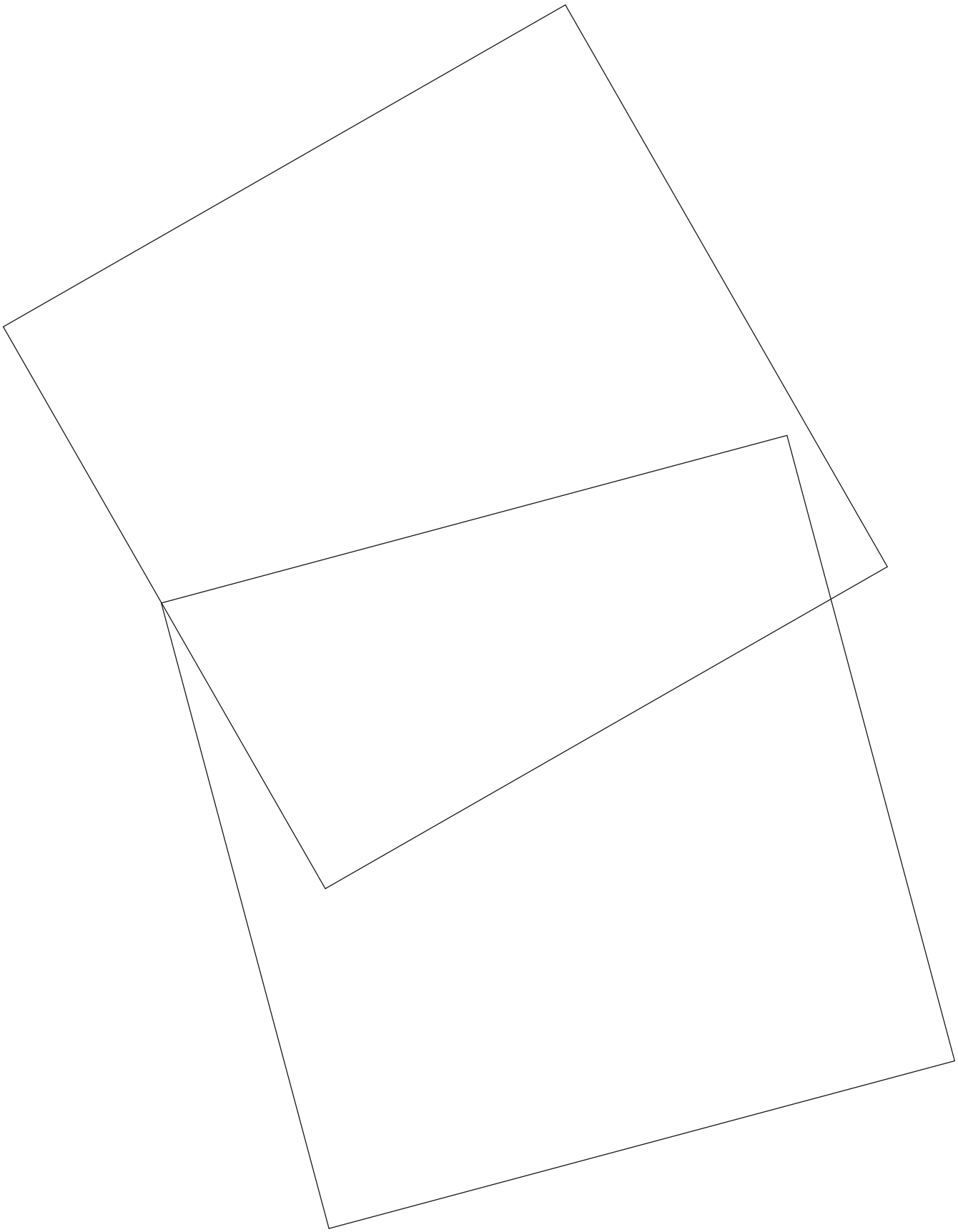

Figure 3

© Hatier 2021 - Reproduction autorisée pour une classe seulement.

Comparer et reproduire des angles - Corrigé

6

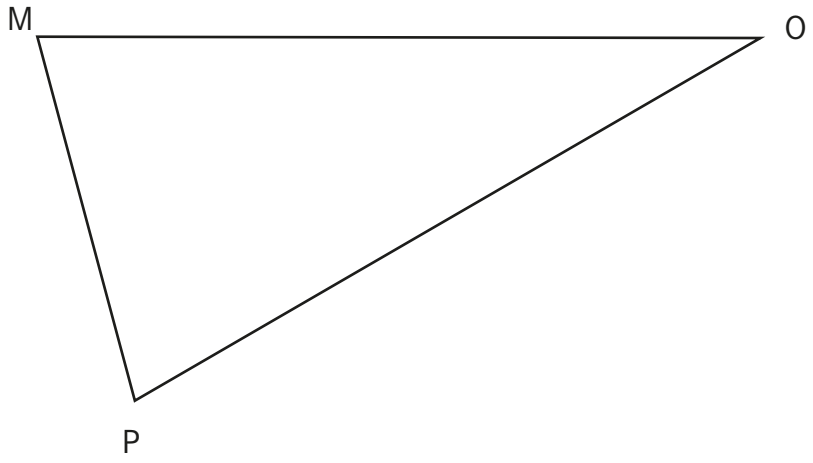

Énigme

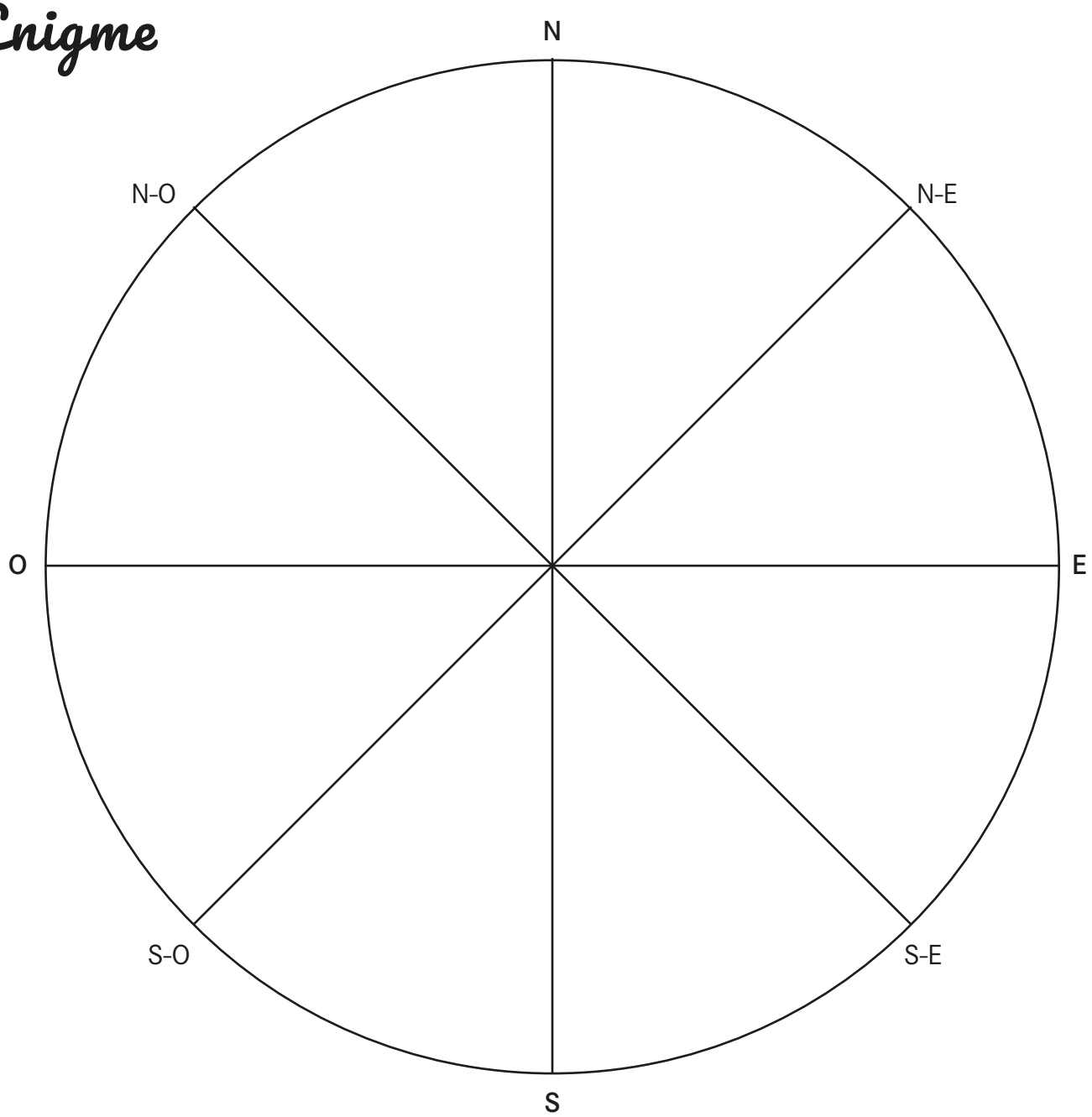